Quiz - Le 06

Name: _____

1.

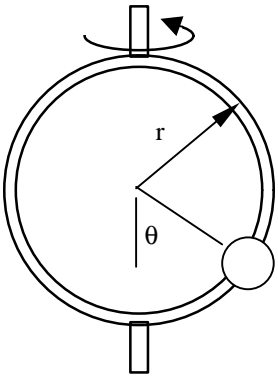

A small bead is carried by a circular hoop which rotates about a fixed vertical axis with a constant angular velocity. Equilibrium is achieved when the angle $\boldsymbol{q}$ is equal to 60 degrees. Draw a clearly labeled FBD and KD of the bead at this angle. Assume that the rod is frictionless.

2. For the two cases shown below, what is the moment about point A due to the force F (give the magnitude and direction)

a)

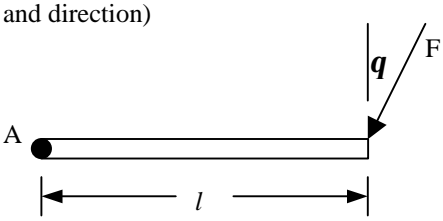

b)

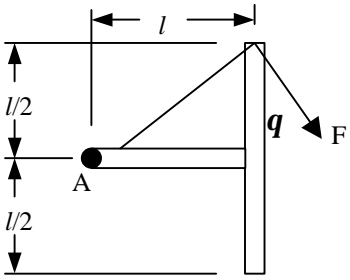

3.

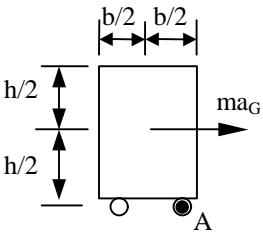

For the kinetic diagram shown below, what is the rate of change of the angular momentum about point A?